Math Name Date , ,

1 Data Handling

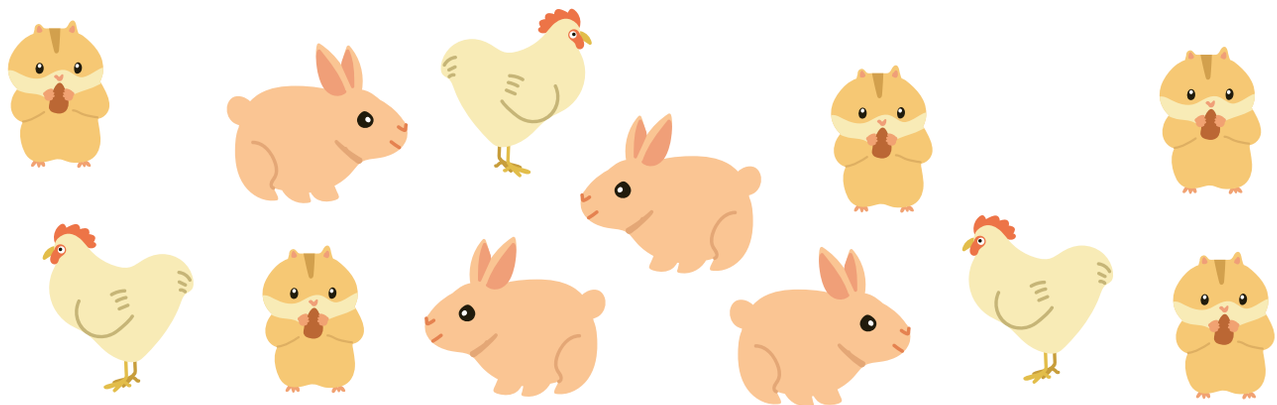

There are various animals.

① Count the number of each animal and color the chart below.

Rabbit	
Hamster	
Chicken	

② Which animal is the most?

③ Which animal is the least?

Free worksheets are available on our website. All rights reserved.