1

◆kg(キログラム),g(グラム)

重さ

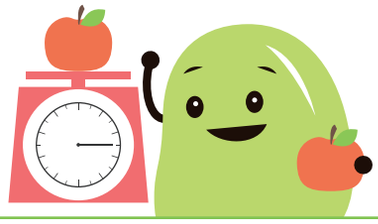

キログラム　　グラム

1 kg ＝ 1000 g

はりのさしている重さは何 g ですか。

①

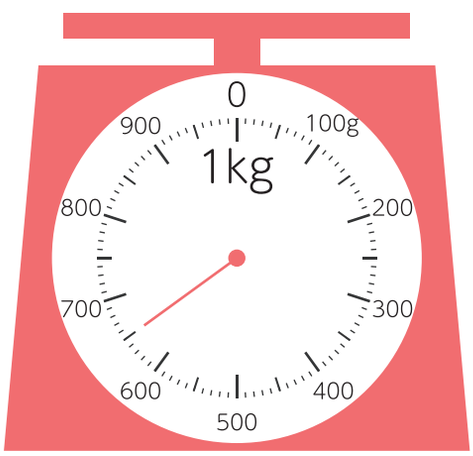

(　　g　)

②

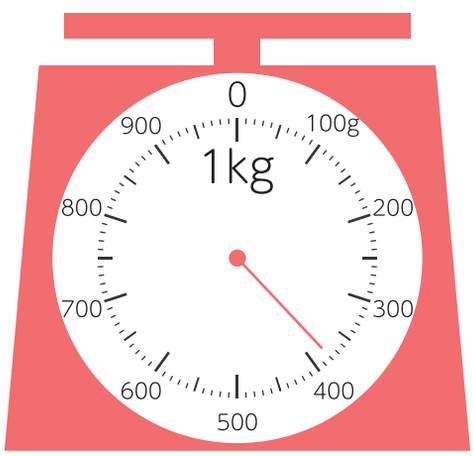

(　　)

③

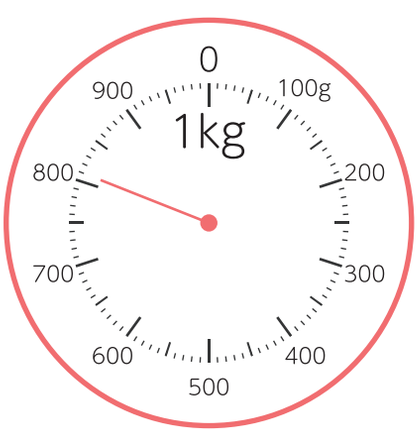

(　　)

④

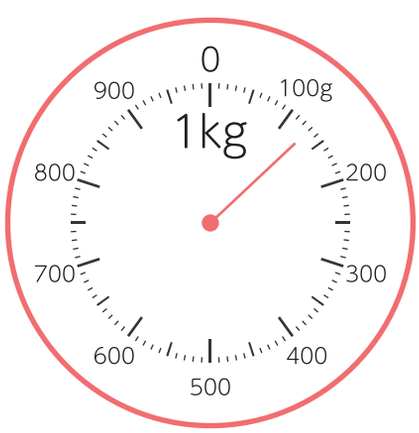

(　　)

まめつぶワーク
(http://mameppu.com/)

当プリントはサイト内で無料ダウンロードできます。データの二次配布、有償配布は禁止です。

2

◆kg(キログラム),g(グラム)

重さ

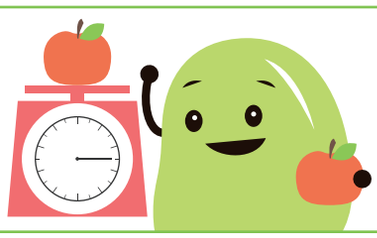

□ はりのさしている重さは何 g ですか。

1 kg = 1000 g

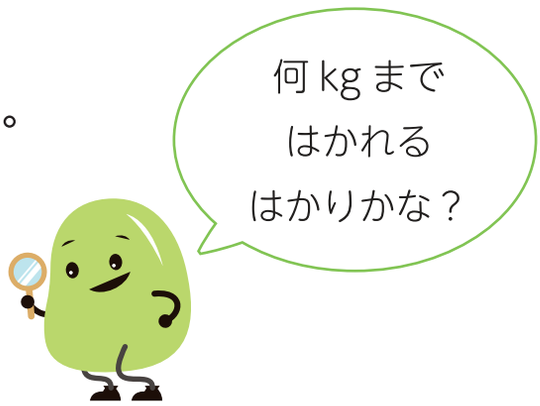

①

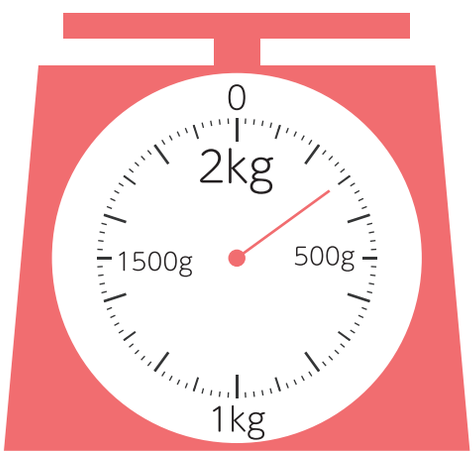

(　　g　)

②

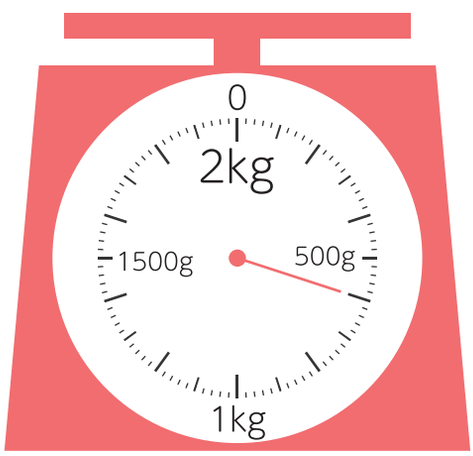

(　　)

③

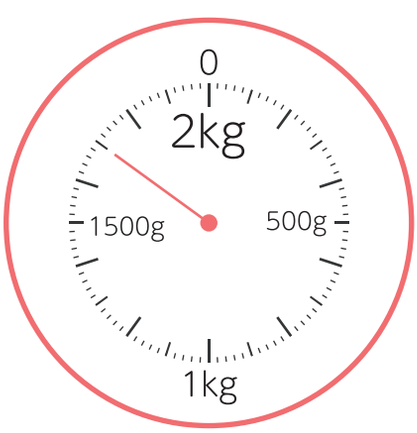

(　　)

④

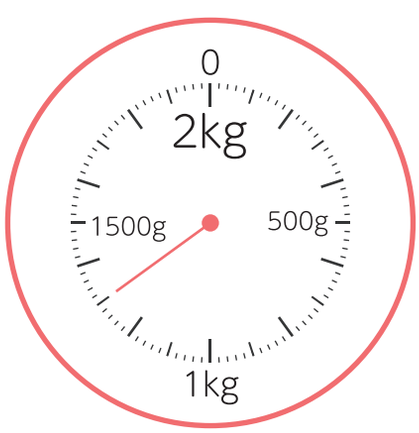

(　　)

当プリントはサイト内で無料ダウンロードできます。データの二次配布、有償配布は禁止です。