Math Name Date , ,

1 Measuring Volume

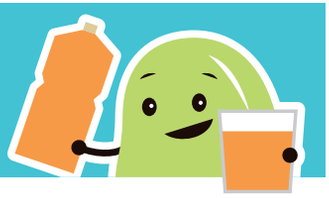

1 L = 10 dL

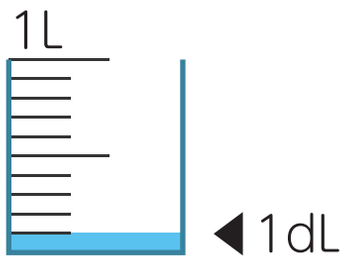

Write down how much water is in each beaker.

1

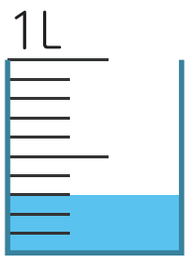

(dL)

2

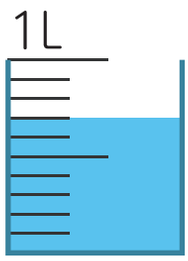

(dL)

3

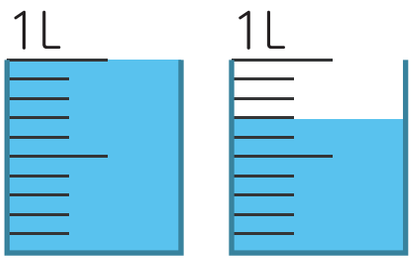

(L dL)

4

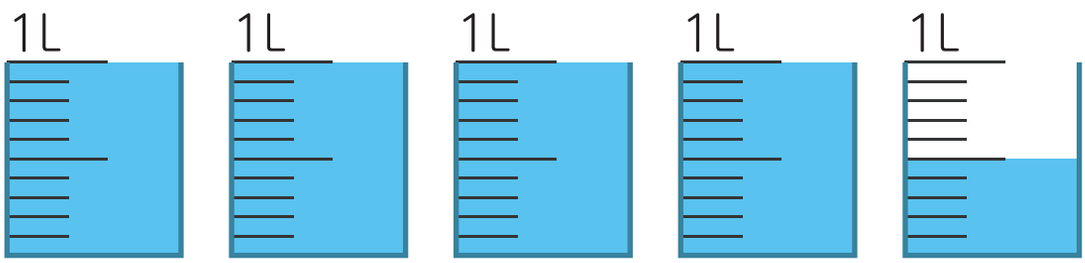

(L dL)

Free worksheets are available on our website. All rights reserved.