Math Name Date , ,

3 Decimal Reading Scales

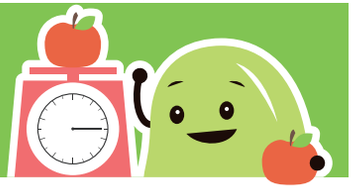

100 g = 0.1 kg

Write down the weight in kilograms (kg).

1

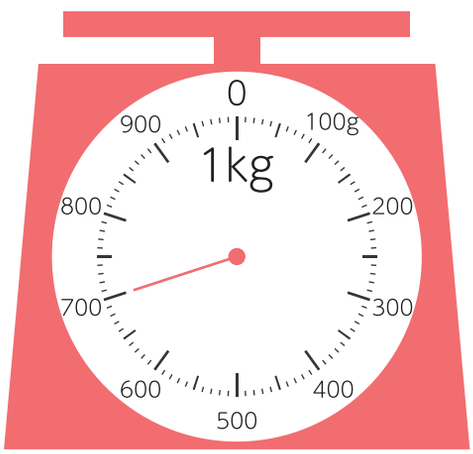

(kg)

2

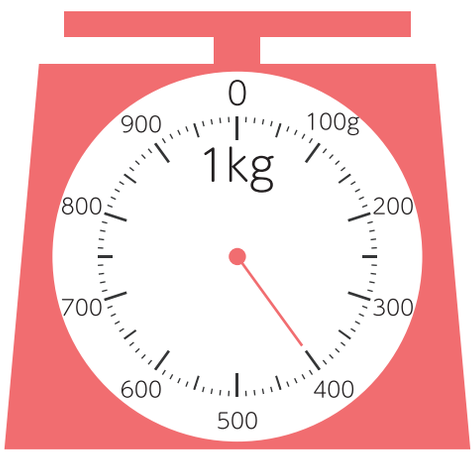

(kg)

3

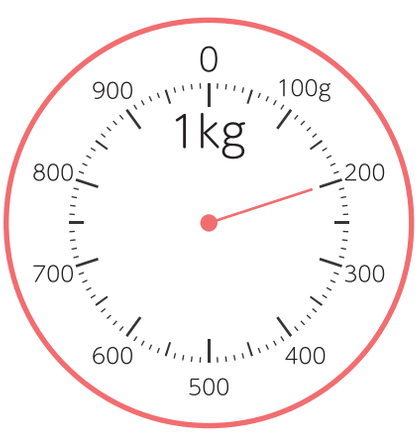

( )

4

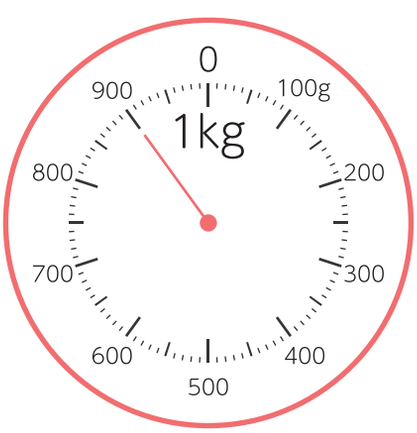

( )

Free worksheets are available on our website. All rights reserved.