Math Name Date , ,

1 Reading Scales

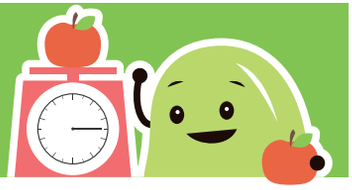

1 kg = 1000 g

Write down the weight in grams (g).

1

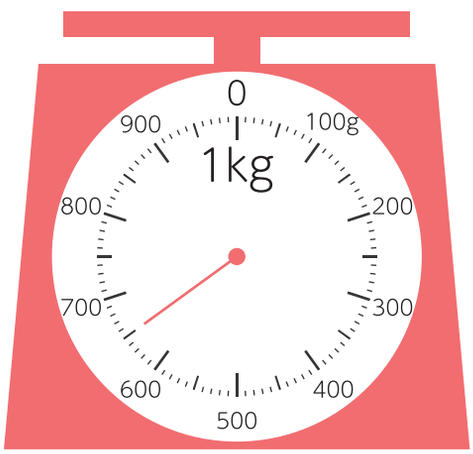

(g)

2

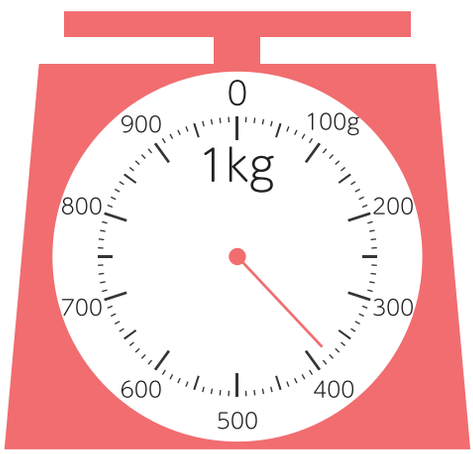

(g)

3

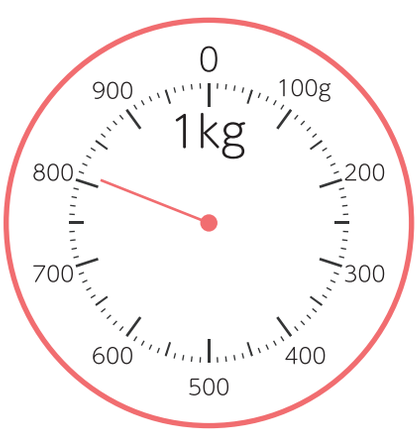

( )

4

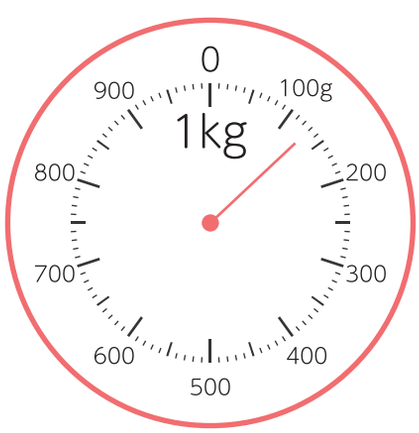

( )

Free worksheets are available on our website. All rights reserved.