1 MISSING NUMBERS 11-20

Name

Write the missing numbers in the blanks.

11		13		15
eleven	twelve	thirteen	fourteen	fifteen
16		18	19	
sixteen	seventeen	eighteen	nineteen	twenty

Mame-Tsubu Work
(https://mameppu.com/en/)
当プリントはサイト内で無料ダウンロードできます。データの二次配布、有償配布は禁止です。
Free worksheets are available on our website. All rights reserved.