1 図形の角

名前

■ つぎの三角形の㋐～㋕の角度を求めましょう。

①

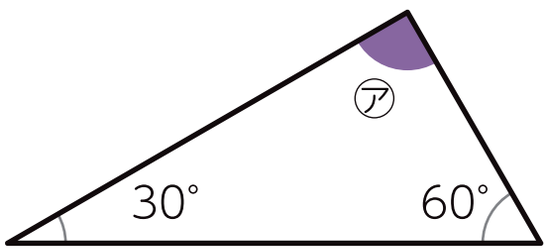

式

答え

②

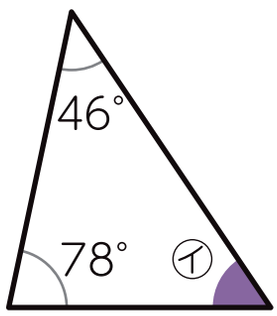

式

答え

③

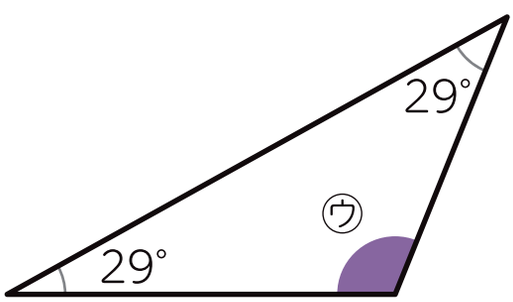

式

答え

④

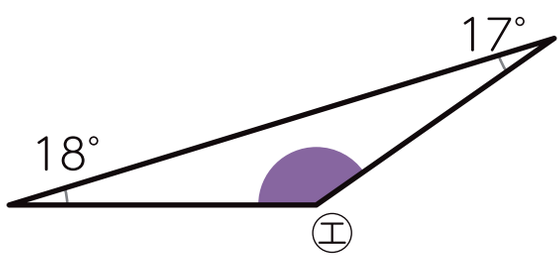

式

答え

⑤

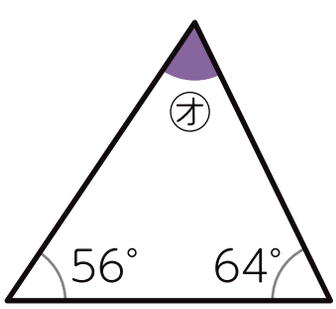

式

答え

⑥

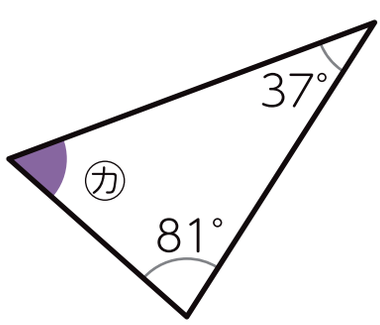

式

答え

当プリントはサイト内で無料ダウンロードできます。データの二次配布、有償配布は禁止です。

2 図形の角

名前

■ つぎの四角形の㋐～㋕の角度を求めましょう。

①

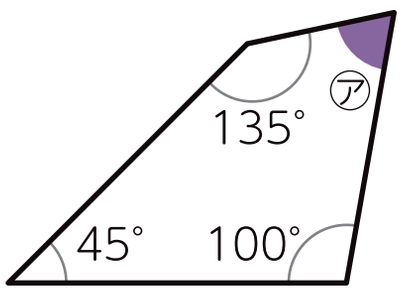

式

答え

②

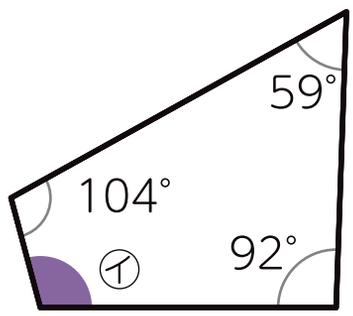

式

答え

③

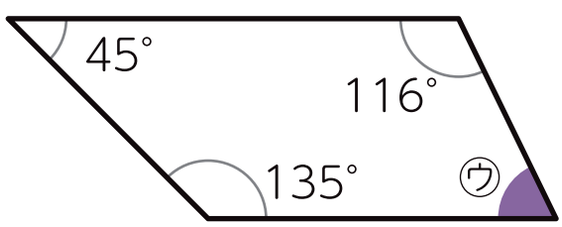

式

答え

④

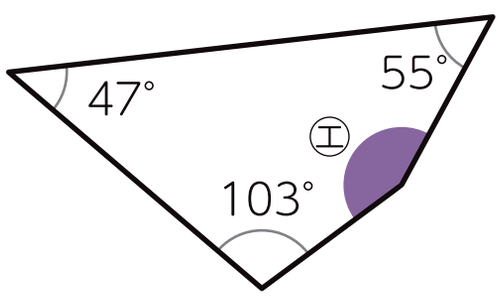

式

答え

⑤

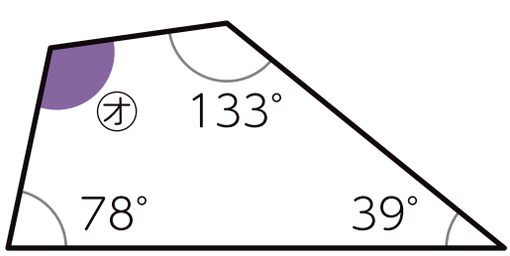

式

答え

⑥

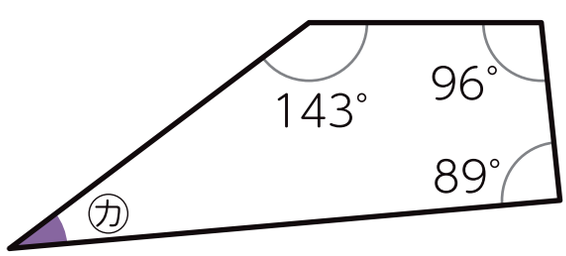

式

答え

まめつぶワーク
(http://mameppu.com/)
当プリントはサイト内で無料ダウンロードできます。データの二次配布、有償配布は禁止です。

3 図形の角

名前

■ つぎの図形の㋐～㋓の角度を求めましょう。

①

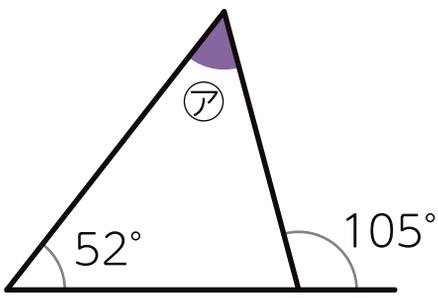

式

答え

②

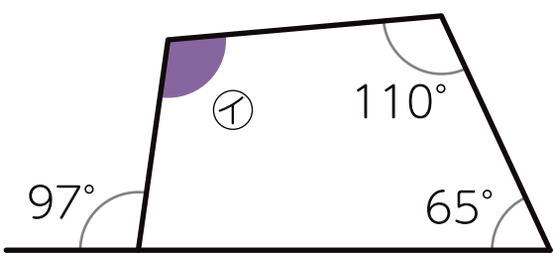

式

答え

③

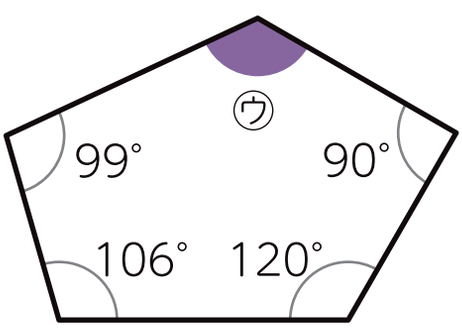

式

答え

④

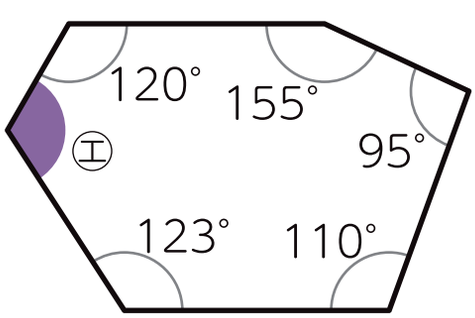

式

答え

当プリントはサイト内で無料ダウンロードできます。データの二次配布、有償配布は禁止です。