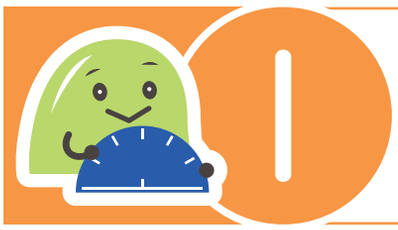

◆角の大きさ

# 角

名前

■ 次の角の大きさを、分度器を使ってはかりましょう。

① (　　)

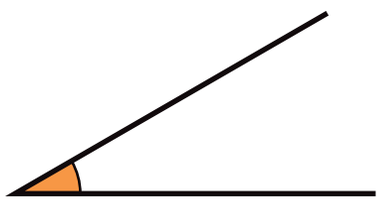

② (　　)

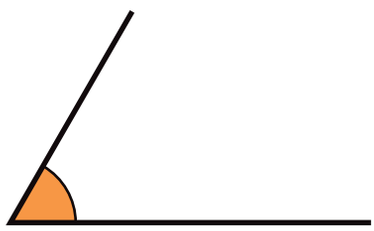

③ (　　)

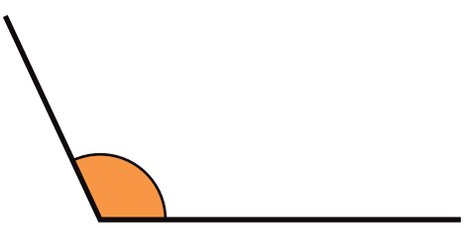

④ (　　)

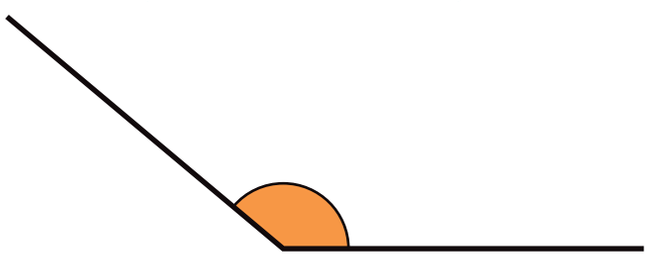

⑤ (　　)

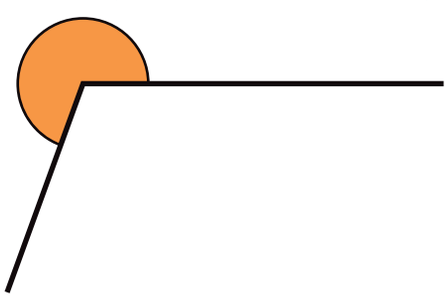

⑥ (　　)

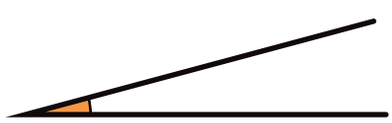

⑦ (　　)

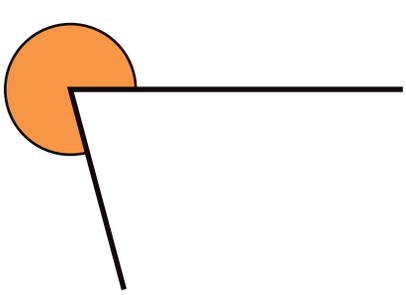

⑧ (　　)

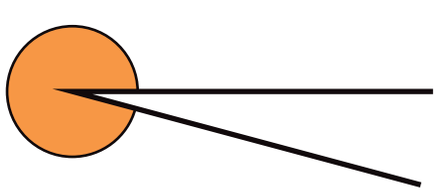



当プリントはサイト内で無料ダウンロードできます。データの二次配布、有償配布は禁止です。